Mystery Money Grid

Can you work out what the missing coins are?

	£0.15	£0.20	£0.22	£0.11	£0.16	£0.14
£0.16	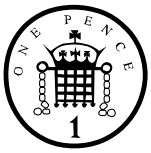	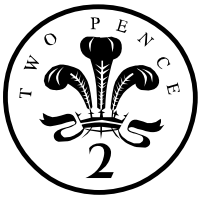		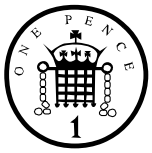	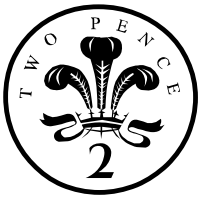	
£0.11		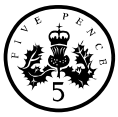	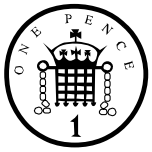	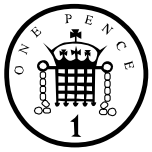		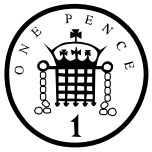
£0.19	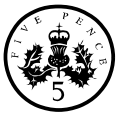	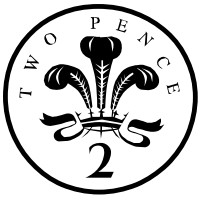		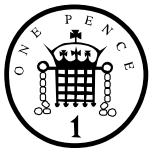	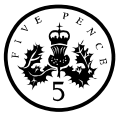	
£0.19		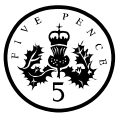		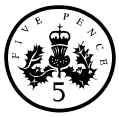	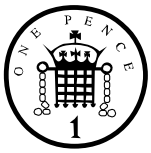	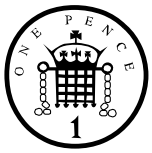
£0.14	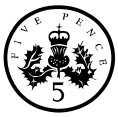	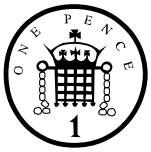	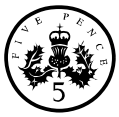			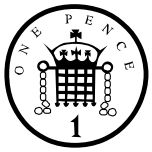
£0.19	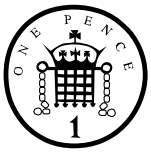	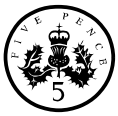		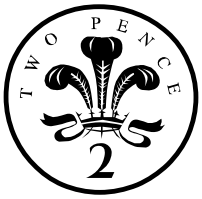	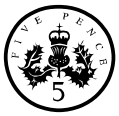	

interactiveResources
www.interactive-resources.co.uk

Mystery Money Grid

Can you work out what the missing coins are?

	£0.15	£0.20	£0.22	£0.11	£0.16	£0.14
£0.16	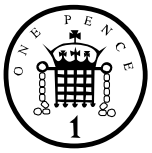	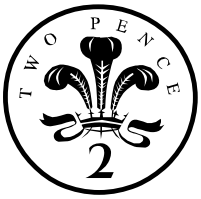	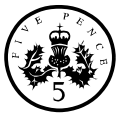	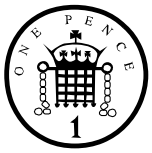	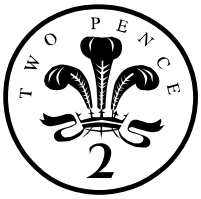	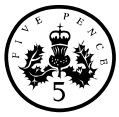
£0.11	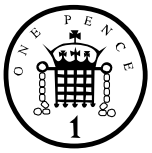	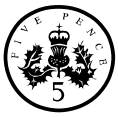	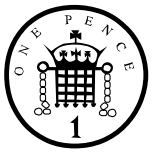	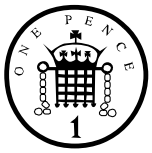	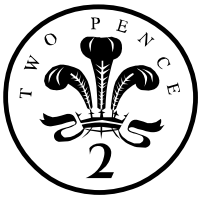	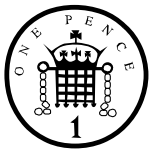
£0.19	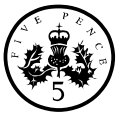	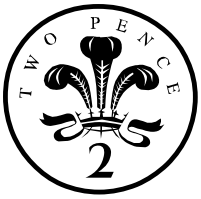	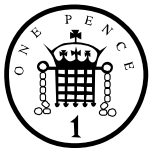	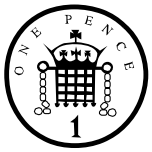	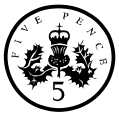	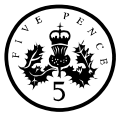
£0.19	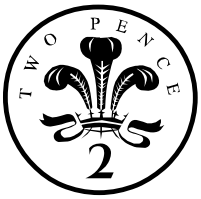	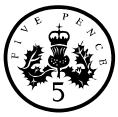	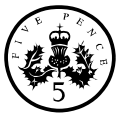	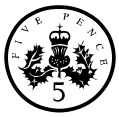	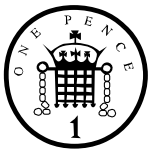	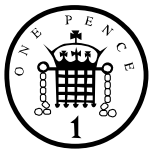
£0.14	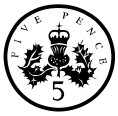	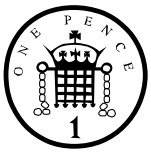	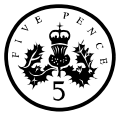	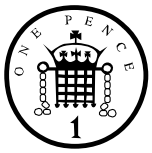	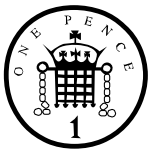	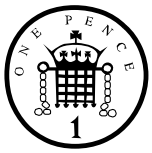
£0.19	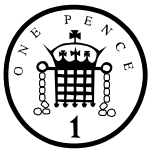	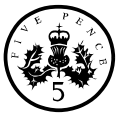	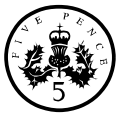	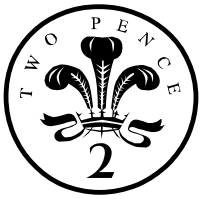	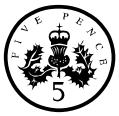	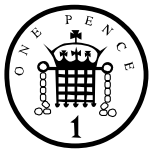

interactiveResources
www.interactive-resources.co.uk