Mystery Money Grid

Can you work out what the missing coins are?

	£0.30	£0.26	£0.20	£0.33	£0.28	£0.33
£0.31		TWO PENCE 2	TWO PENCE 2	TEN PENCE 10		FIVE PENCE 5
£0.21	TWO PENCE 2		FIVE PENCE 5	ONE PENCE 1		ONE PENCE 1
£0.23		ONE PENCE 1	ONE PENCE 1	ONE PENCE 1		FIVE PENCE 5
£0.50		TEN PENCE 10	TEN PENCE 10	TEN PENCE 10	FIVE PENCE 5	
£0.29	TEN PENCE 10	ONE PENCE 1	ONE PENCE 1			TWO PENCE 2
£0.16	ONE PENCE 1			ONE PENCE 1	ONE PENCE 1	TEN PENCE 10

interactiveResources
www.interactive-resources.co.uk

Mystery Money Grid

Can you work out what the missing coins are?

	£0.30	£0.26	£0.20	£0.33	£0.28	£0.33
£0.31	TWO PENCE 2	TWO PENCE 2	TWO PENCE 2	TEN PENCE 10	TEN PENCE 10	FIVE PENCE 5
£0.21	TWO PENCE 2	TEN PENCE 10	FIVE PENCE 5	ONE PENCE 1	TWO PENCE 2	ONE PENCE 1
£0.23	TEN PENCE 10	ONE PENCE 1	ONE PENCE 1	ONE PENCE 1	FIVE PENCE 5	FIVE PENCE 5
£0.50	FIVE PENCE 5	TEN PENCE 10	TEN PENCE 10	TEN PENCE 10	FIVE PENCE 5	TEN PENCE 10
£0.29	TEN PENCE 10	ONE PENCE 1	ONE PENCE 1	TEN PENCE 10	FIVE PENCE 5	TWO PENCE 2
£0.16	ONE PENCE 1	TWO PENCE 2	ONE PENCE 1	ONE PENCE 1	ONE PENCE 1	TEN PENCE 10

interactiveResources
www.interactive-resources.co.uk