Mystery Money Grid

Can you work out what the missing coins are?

	£1.18	£1.72	£0.86	£3.13	£0.83	£2.70
£0.64	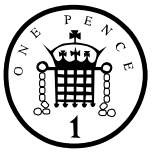	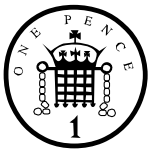			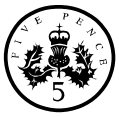	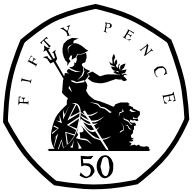
£2.24	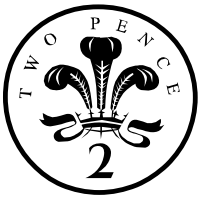			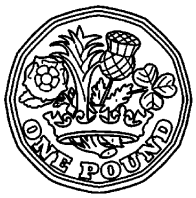	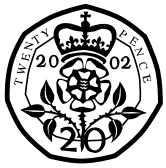	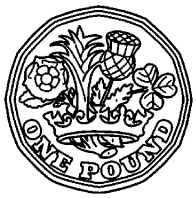
£3.15	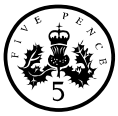	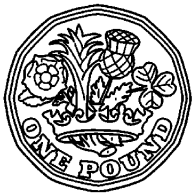		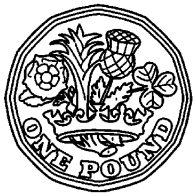		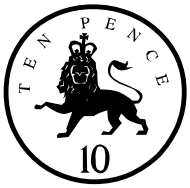
£1.32	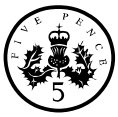	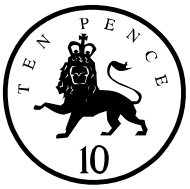	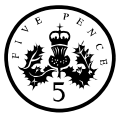		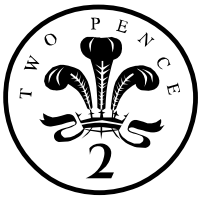	
£2.31	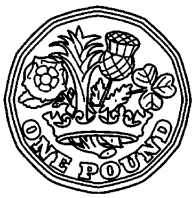	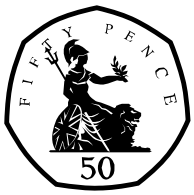		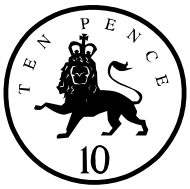	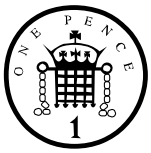	
£0.76			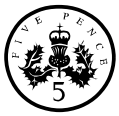	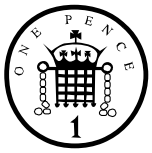	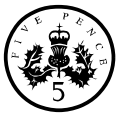	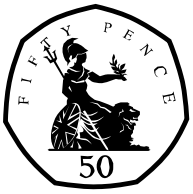

interactiveResources
www.interactive-resources.co.uk

Mystery Money Grid

Can you work out what the missing coins are?

	£1.18	£1.72	£0.86	£3.13	£0.83	£2.70
£0.64	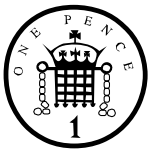	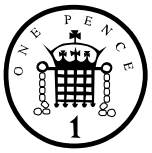	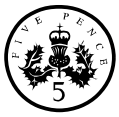	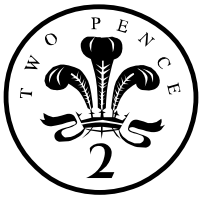	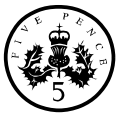	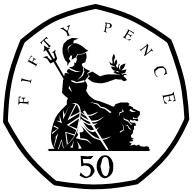
£2.24	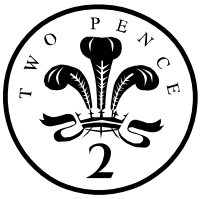	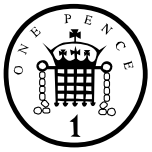	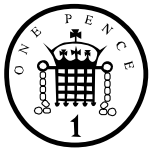	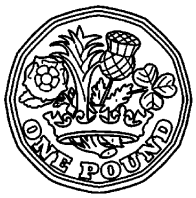	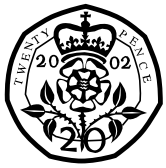	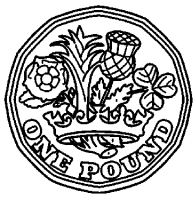
£3.15	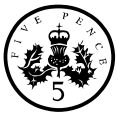	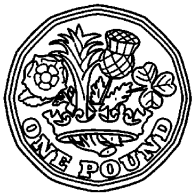	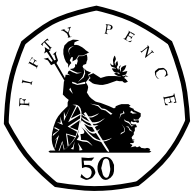	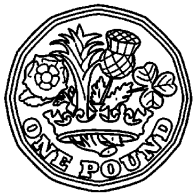	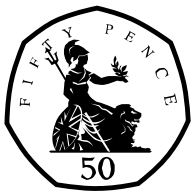	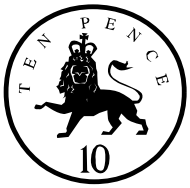
£1.32	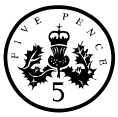	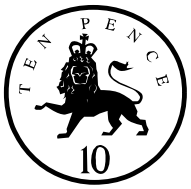	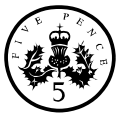	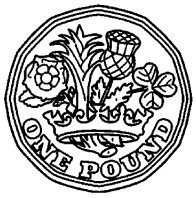	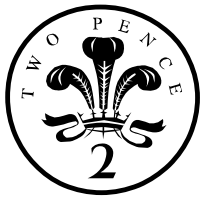	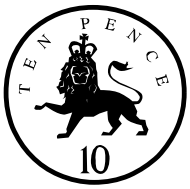
£2.31	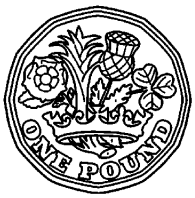	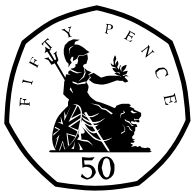	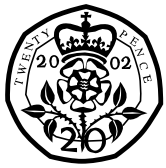	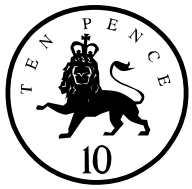	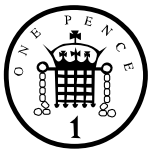	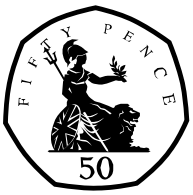
£0.76	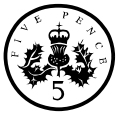	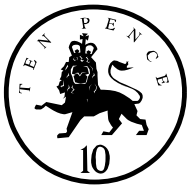	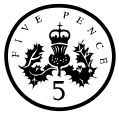	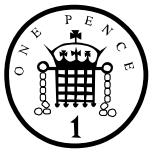	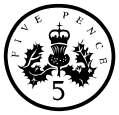	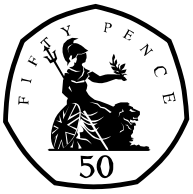

interactiveResources
www.interactive-resources.co.uk